math Antics Exercises

Name:

Date:

Triangles

1

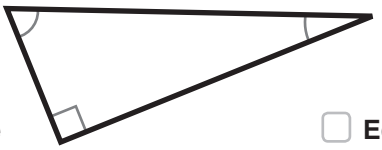

Classify this triangle. Check any that apply.

- ☐ Acute
- ☐ Right
- ☐ Obtuse
- ☐ Equilateral
- ☐ Isosceles
- ☐ Scalene

2

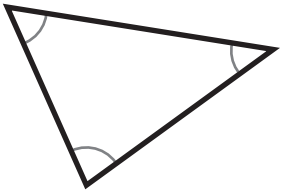

Classify this triangle. Check any that apply.

- ☐ Acute
- ☐ Right
- ☐ Obtuse
- ☐ Equilateral
- ☐ Isosceles
- ☐ Scalene

3

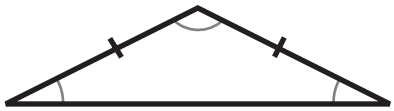

Classify this triangle. Check any that apply. (the marked sides are the same length)

- ☐ Acute
- ☐ Right
- ☐ Obtuse
- ☐ Equilateral
- ☐ Isosceles
- ☐ Scalene

4

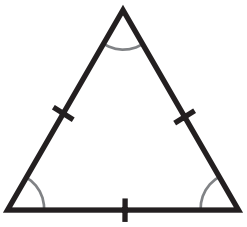

Classify this triangle. Check any that apply. (the marked sides are the same length)

- ☐ Acute
- ☐ Right
- ☐ Obtuse
- ☐ Equilateral
- ☐ Isosceles
- ☐ Scalene

5

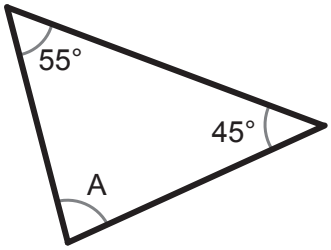

Find the unknown angle.

6

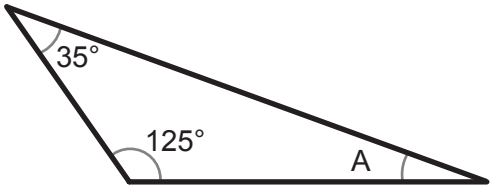

Find the unknown angle.

7

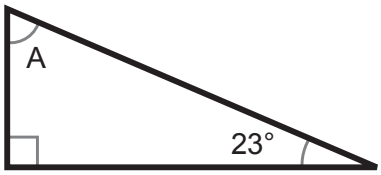

Find the unknown angle.

8

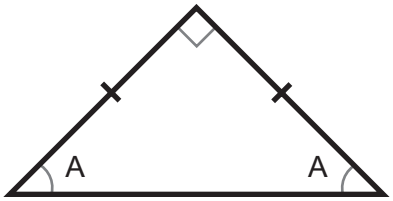

Find the unknown angle.

© 2013 Math Plus Motion, LLC